Telling the Time: Practice

Read eight clocks and write each time, then draw the hands on four more. Keep the Telling the Time chart beside you to check your answers.

Read each clock and write the time on the line.

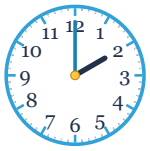

_____

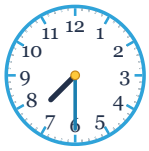

_____

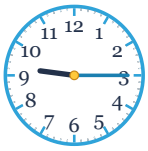

_____

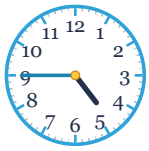

_____

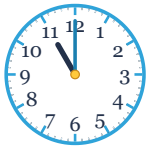

_____

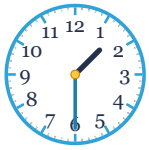

_____

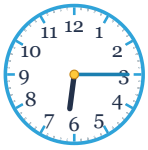

_____

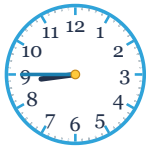

_____

Now draw the hands to show each time.

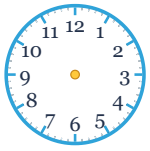

5 o'clock

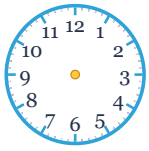

half past 10

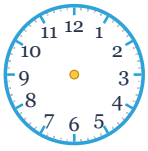

quarter past 3

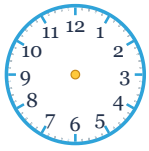

quarter to 1

Name: _____ Remember: short hand for the hour, long hand for the minutes.